KENDRIYA VIDYALAYA IIT CAMPUS CHENNAI-36

WORKSHEET-1 **MONTH: JUNE / JULY**

CLASS: II **SUBJECT: MATHEMATICS**

FLASH CARD

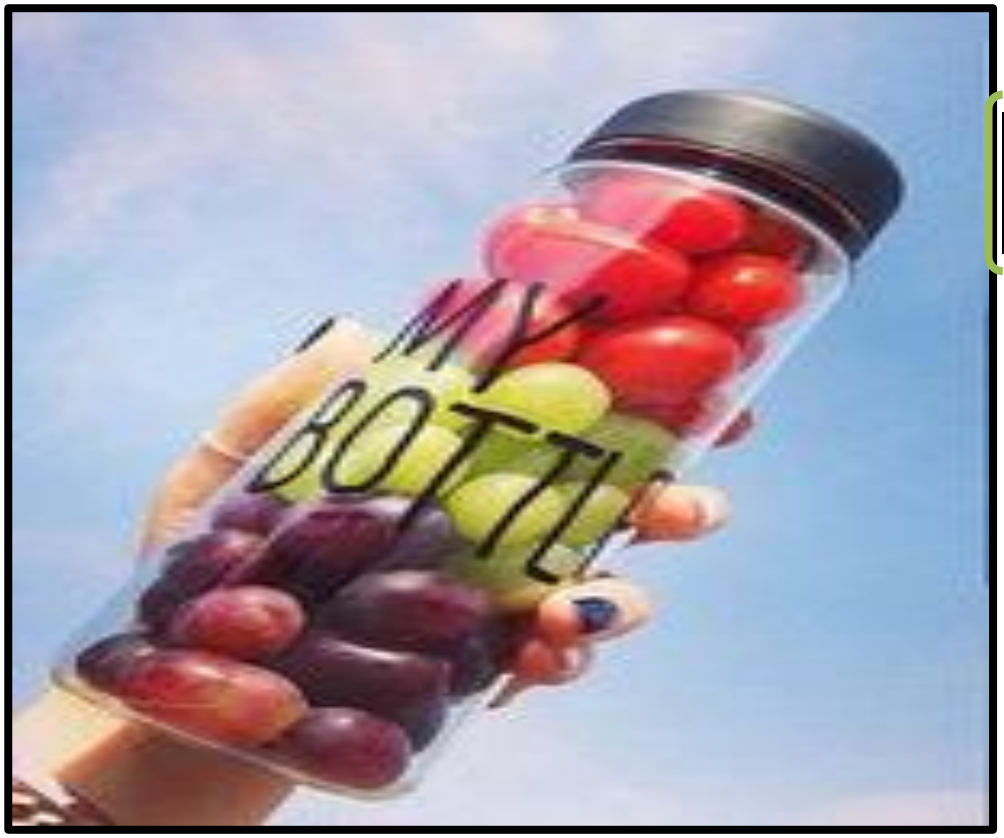

100 grams

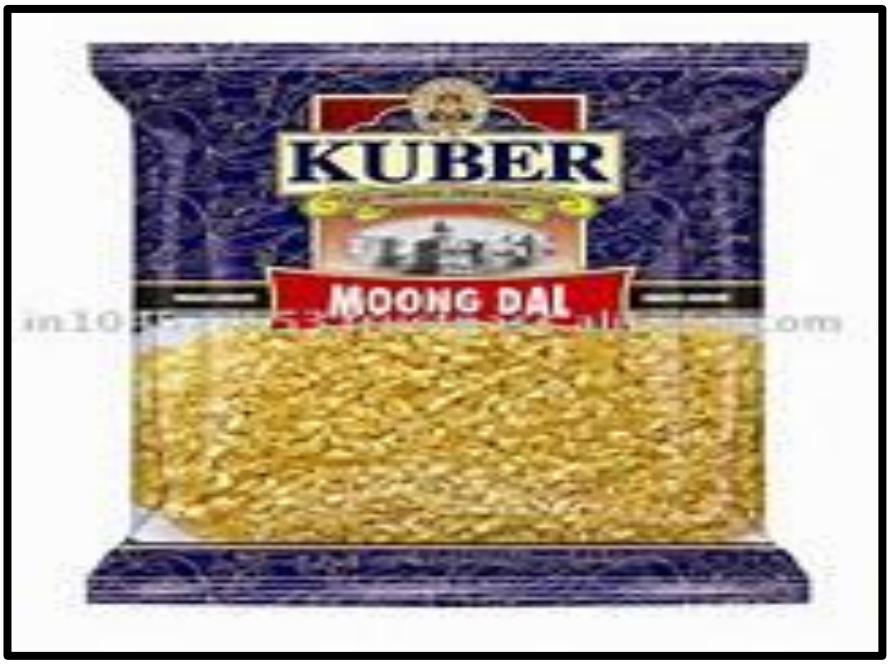

1 kg

KENDRIYA VIDYALAYA IIT CAMPUS CHENNAI-36

II. M.3.FC2

FLASH CARD

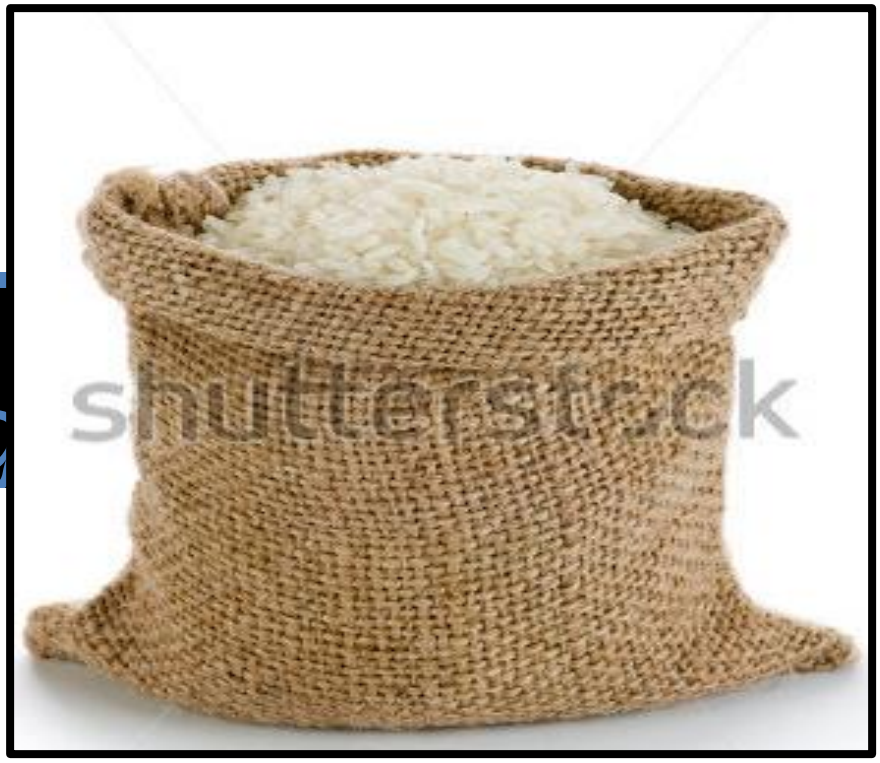

50 kg

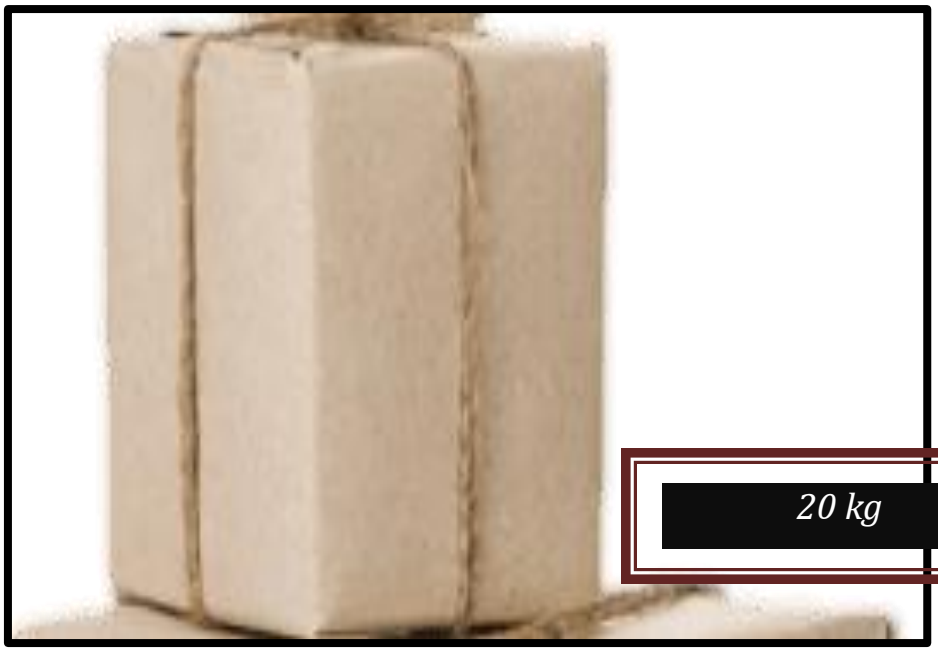

20 kg

ACTIVITY SHEET

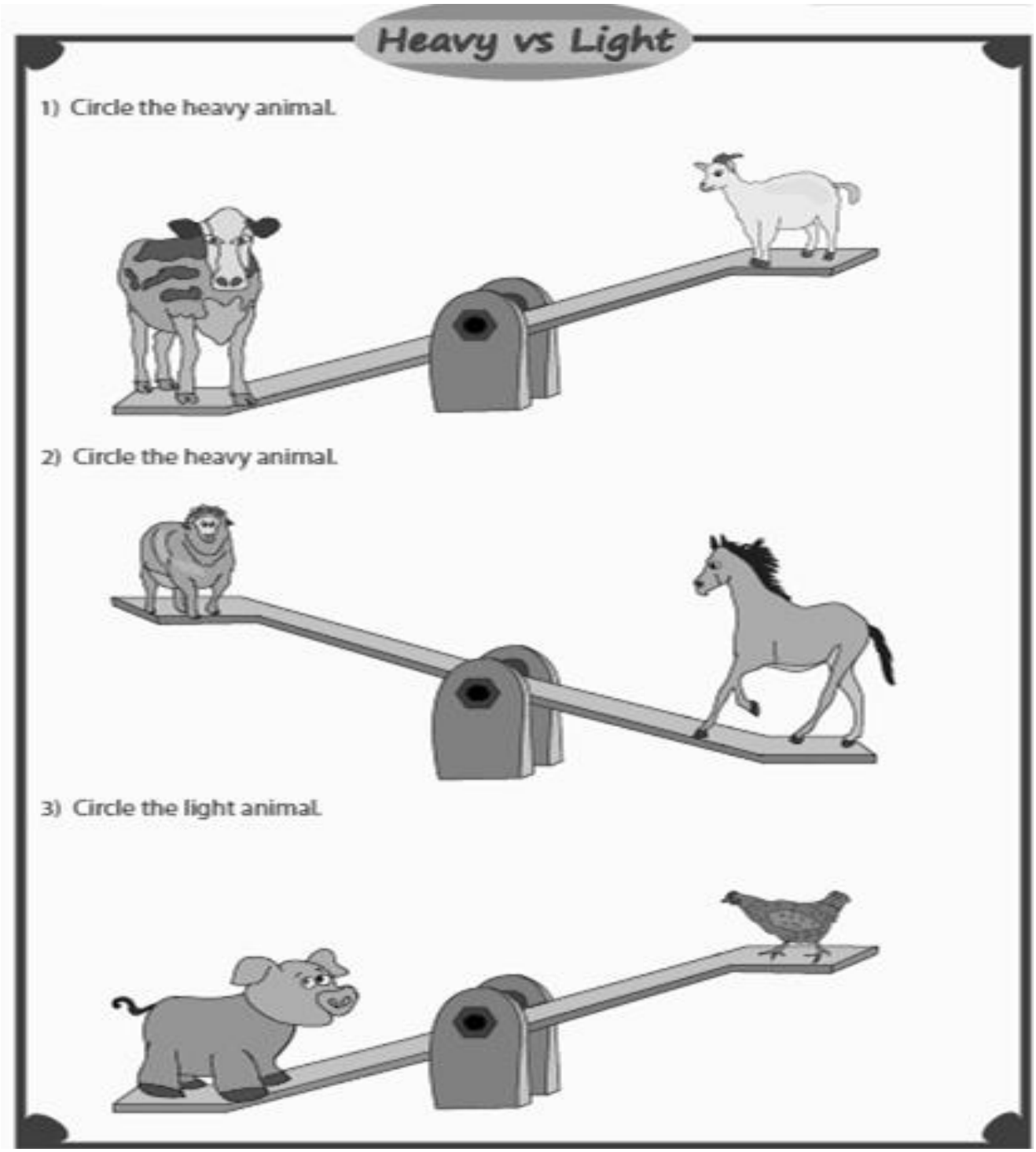

Observe the picture. The heavier side goes down

ACTIVITY SHEET

Heavy vs Light

1)

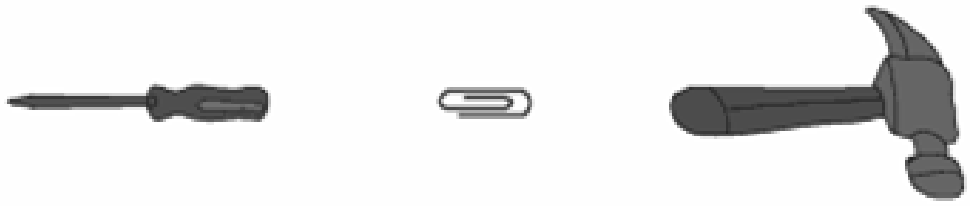

Circle the heaviest object.

2)

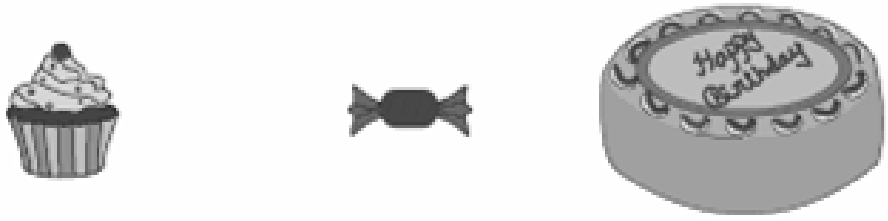

Circle the lightest object.

3)

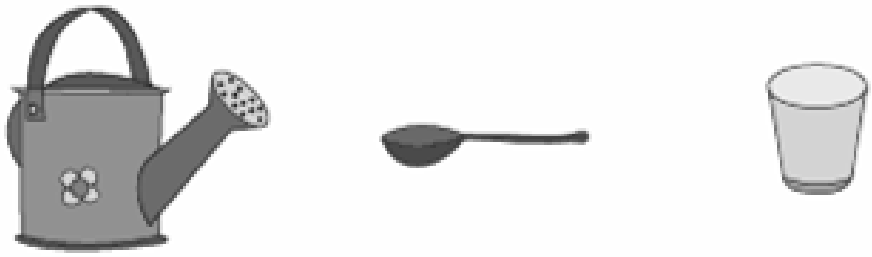

Circle the heaviest object.

4)

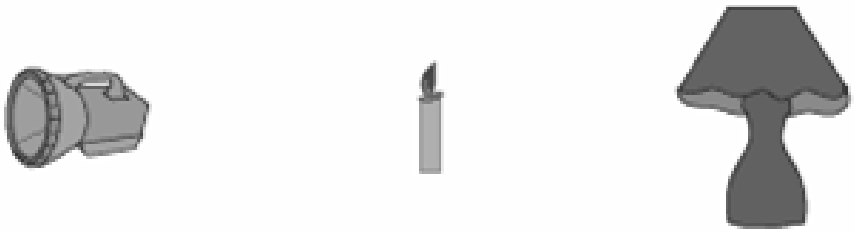

Circle the lightest object.

ACTIVITY SHEET

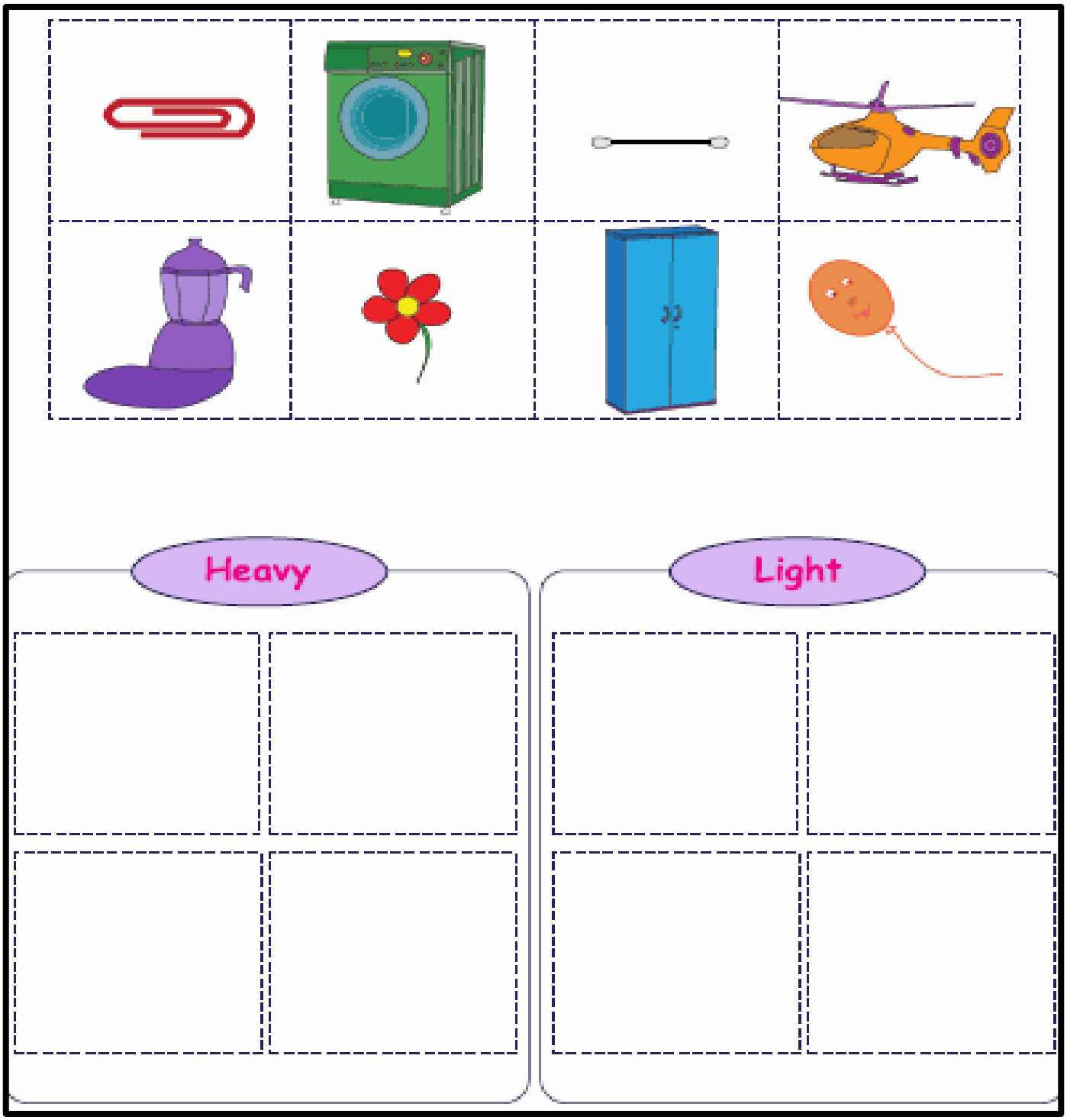

Cut the picture and paste in the correct box

ACTIVITY SHEET

Heavy vs Light

Tick the correct choice that best describes the weight of each object.

1)

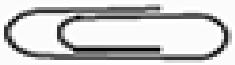

☐ Heavy ☐ Light

2)

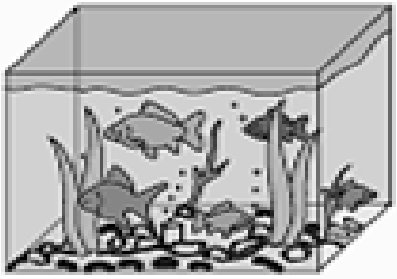

☐ Heavy ☐ Light

3)

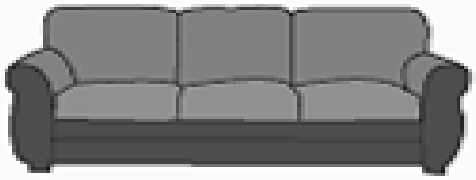

☐ Heavy ☐ Light

4)

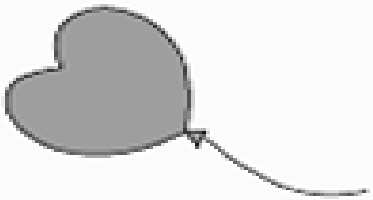

☐ Heavy ☐ Light

5)

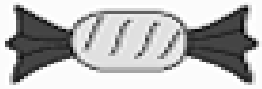

☐ Heavy ☐ Light

6)

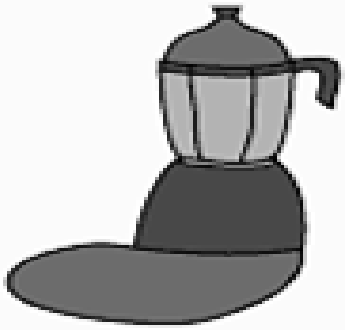

☐ Heavy ☐ Light

ACTIVITY SHEET

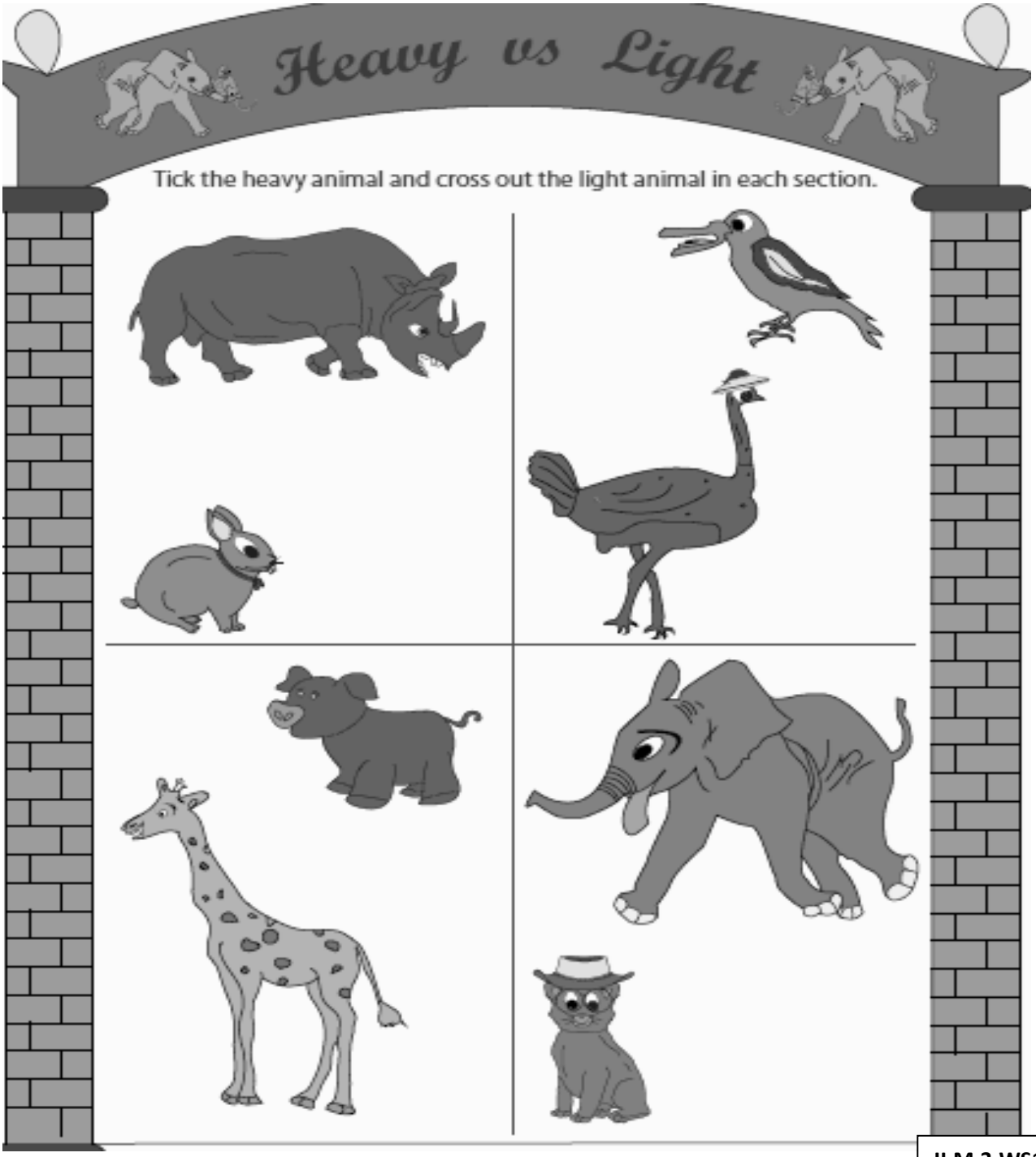

Encircle the animal which can carry more weight

KENDRIYA VIDYALAYA IIT CAMPUS CHENNAI-36

FIRST TERM WORKSHEET-1 MONTH: JUNE / JULY

CLASS: II SUBJECT: MATHEMATICS

KNOWLEDGE

Match the picture of the animals with the weights they can carry

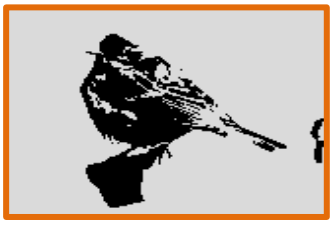

100 kilograms

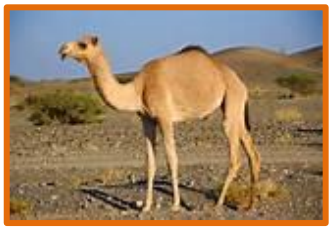

10 kilograms

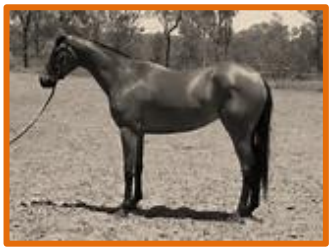

50 grams

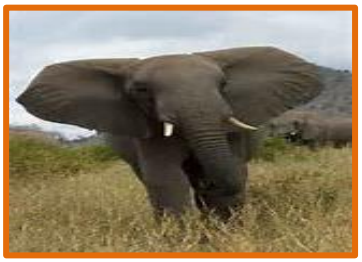

500 kilograms

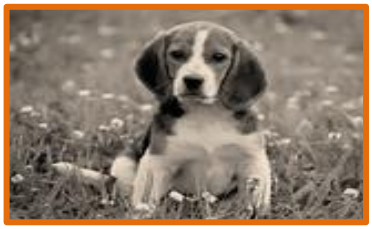

300 kilograms